What Surrounds Us?

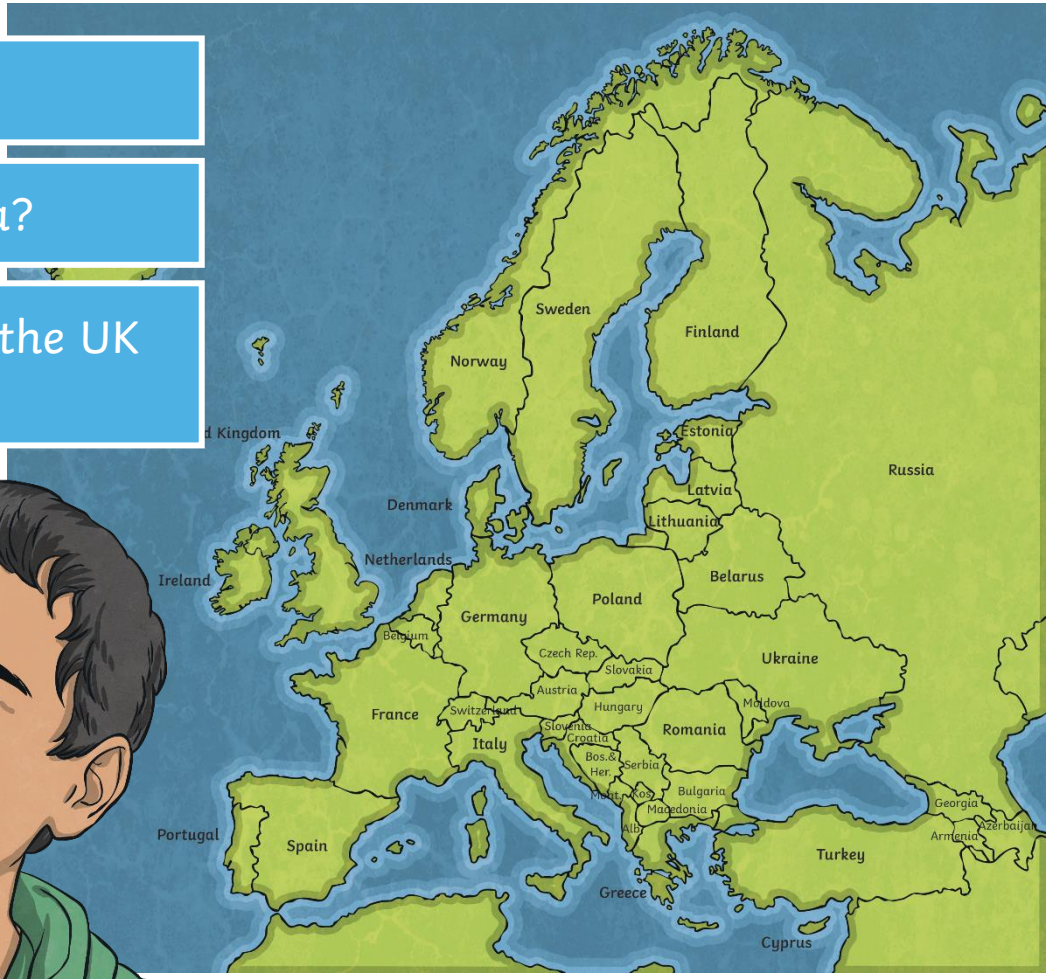

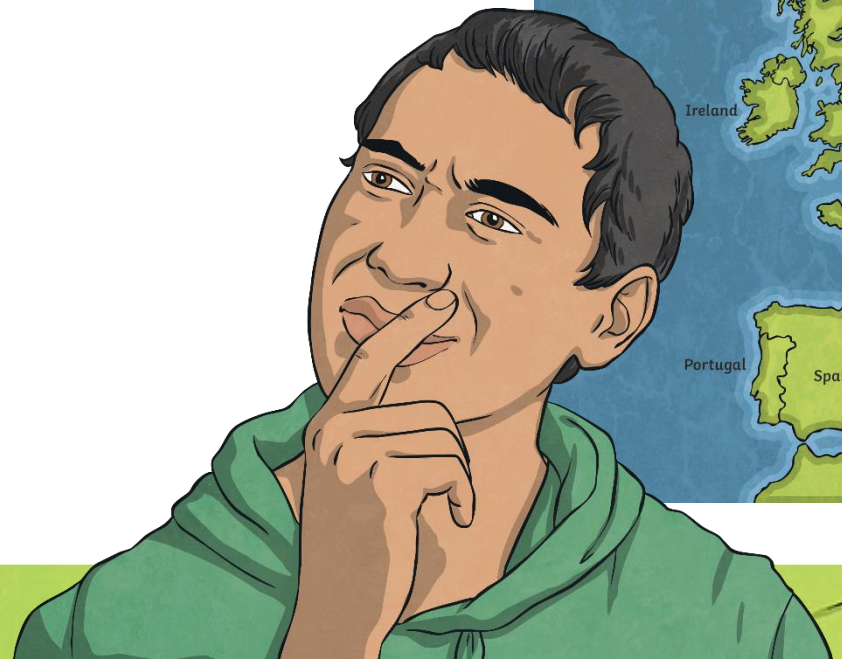

? Where is the UK?

? Can you find Austria?

? On the map, how is the UK different to Austria?

twinkl.com

The Seas Around Us

Whole Class

? Do you know where each label should go?

? Can you have a go at labelling the first activity?

Irish Sea

English Channel

North Sea

Atlantic Ocean

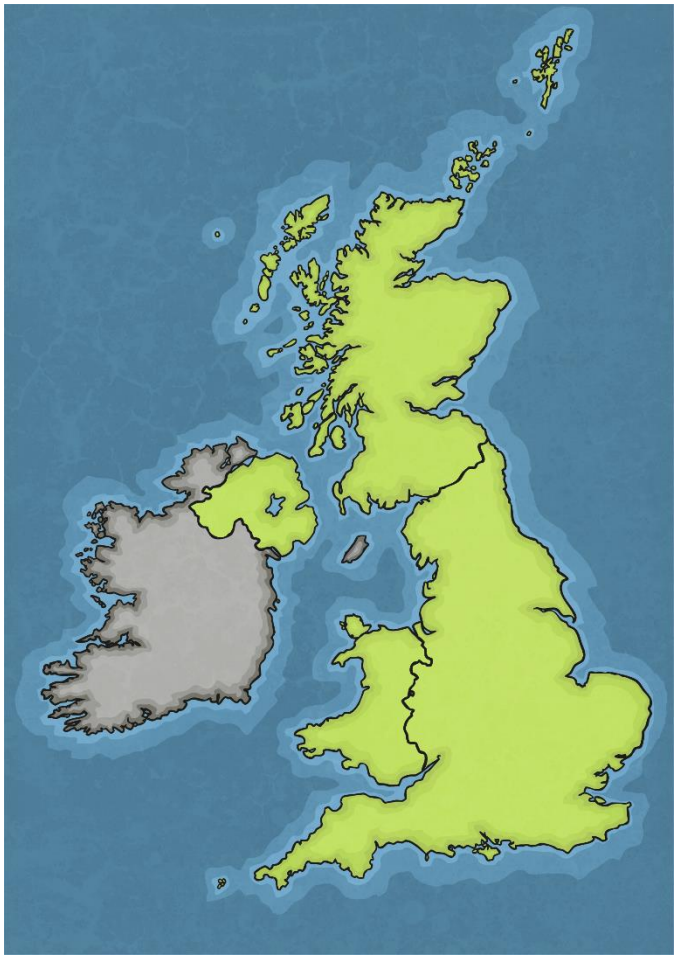

twinkl.com

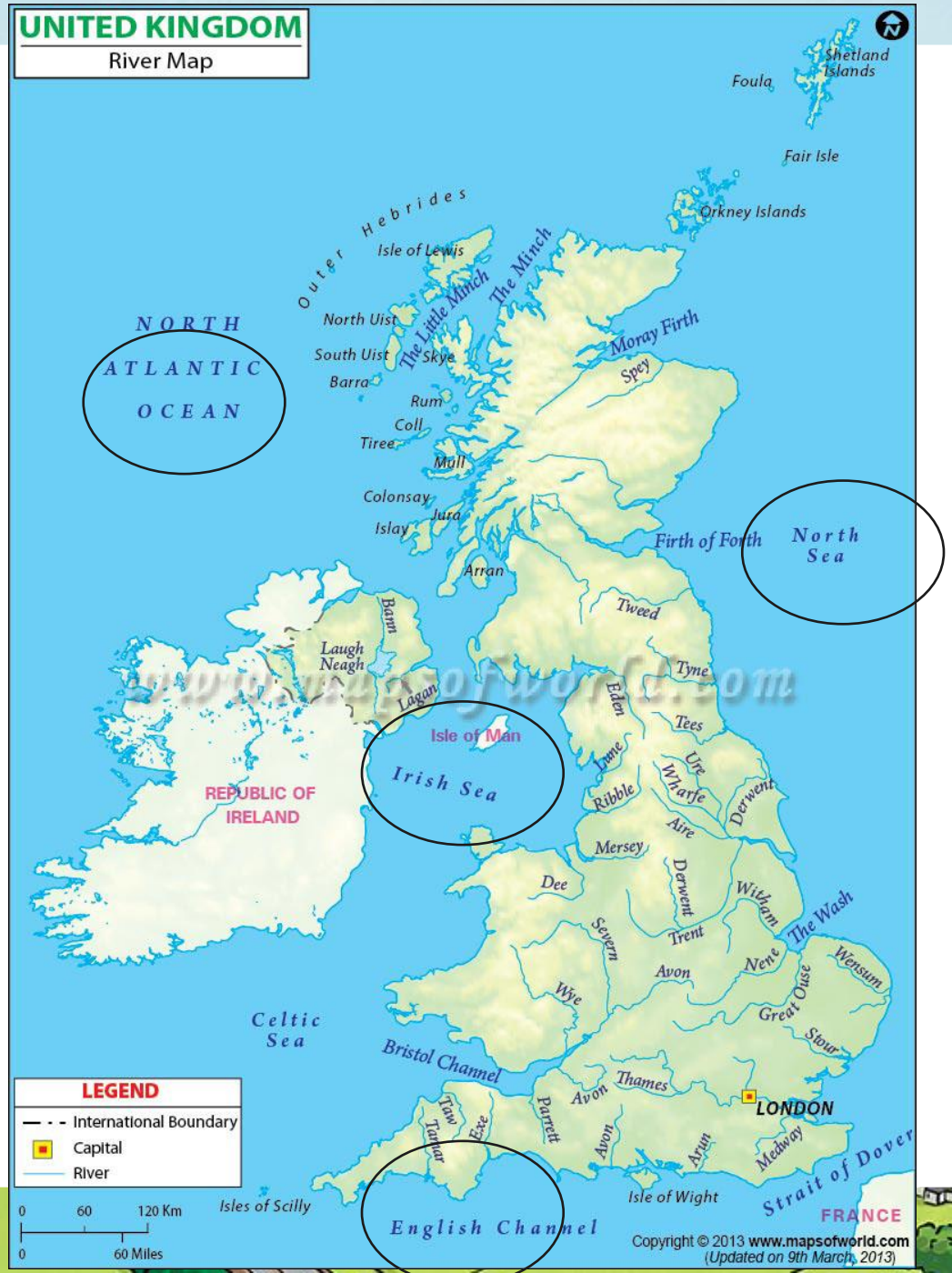
UNITED KINGDOM
River Map
Shetland Islands
Foula
Fair Isle
Orkney Islands
Outer Hebrides
Isle of Lewis
The Minch
The Little Minch
North Uist
South Uist
Skye
Barra
Rum
Coll
Tiree
Mull
Colonsay
Jura
Islay
Arran
NORTH ATLANTIC OCEAN
Moray Firth
Spey
Firth of Forth
North Sea
Tweed
Tyne
Tees
Eden
Ure
Lune
Wharfe
Ribble
Derwent
Aire
Mersey
Dee
Derwent
Witham
The Wash
Severn
Trent
Nene
Avon
Wensum
Wye
Great Ouse
Stour
Celtic Sea
Bristol Channel
Thames
Avon
Parrett
Taw
Tamar
Exe
Avon
Arun
Medway
LONDON
Strait of Dover
Isle of Wight
Isles of Scilly
English Channel
FRANCE
Lagan
Lough Neagh
Bann
Isle of Man
Irish Sea
REPUBLIC OF IRELAND
LEGEND
International Boundary
Capital
River
0 60 120 Km
0 60 Miles
Copyright © 2013 www.mapsofworld.com
(Updated on 9th March, 2013)

Rivers of the UK

Whole Class

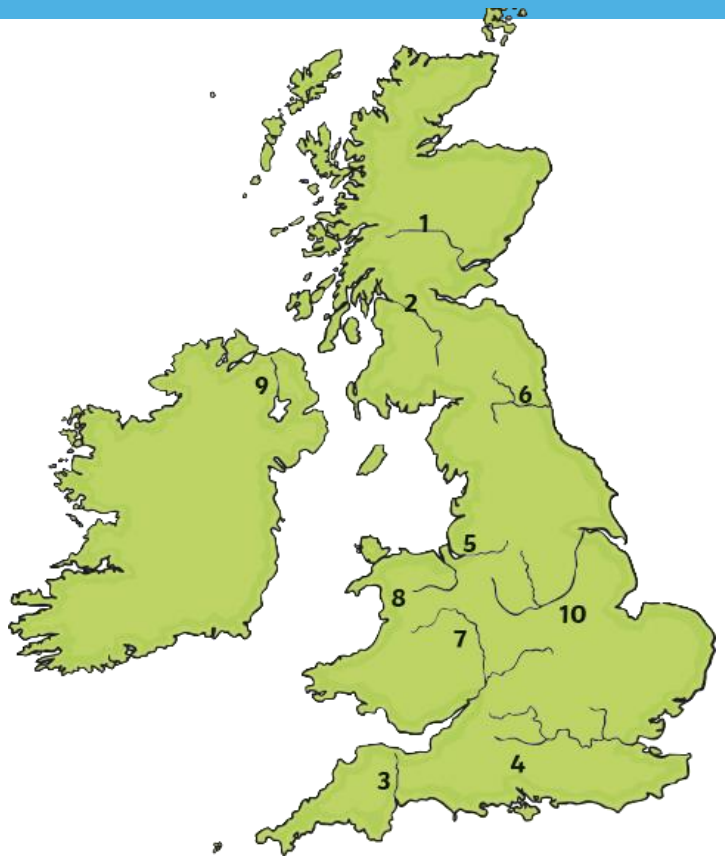

Have a go at matching the rivers in activity 2 to the numbers on your map.

? Which seas do they flow into?

twinkl.com

Where Do Rivers Go?

Whole Class

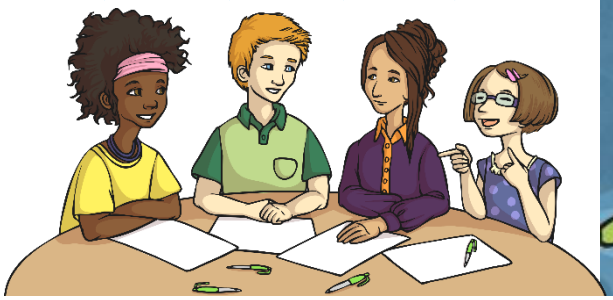

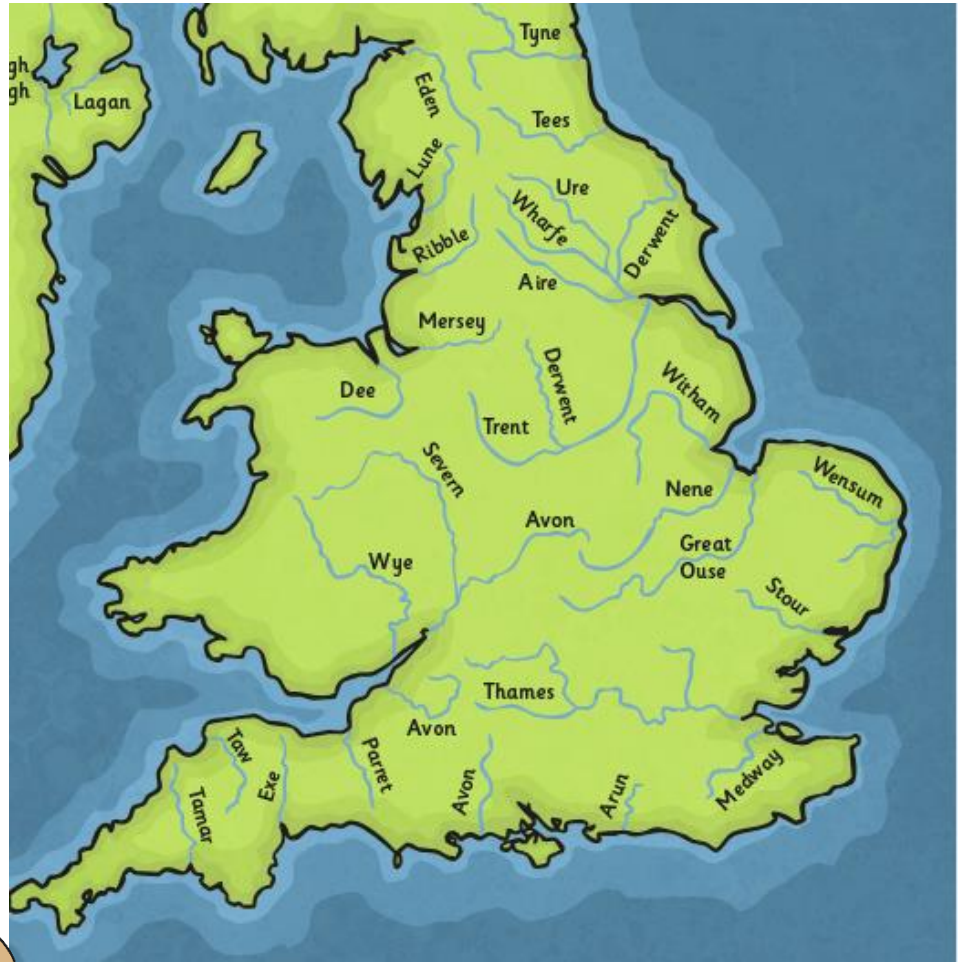

? Can you find the River Thames?

? Where does it start?

? Where does it end?

Did you put any rivers in the right place?

twinkl.com